Ejercicio de identificación de válvulas

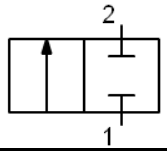		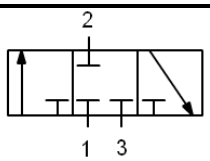	
	Válvula 2/2 normalmente abierta	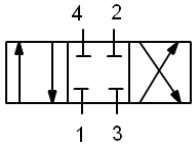	
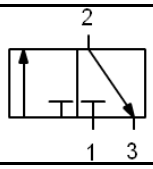		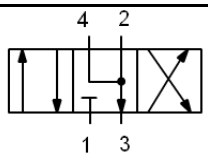	
	Válvula 3/2 normalmente abierta	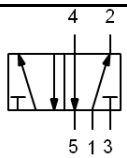	
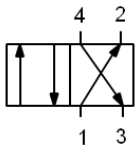		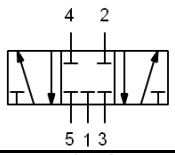	
	Válvula 4/2 normalmente cerrada	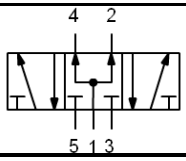	